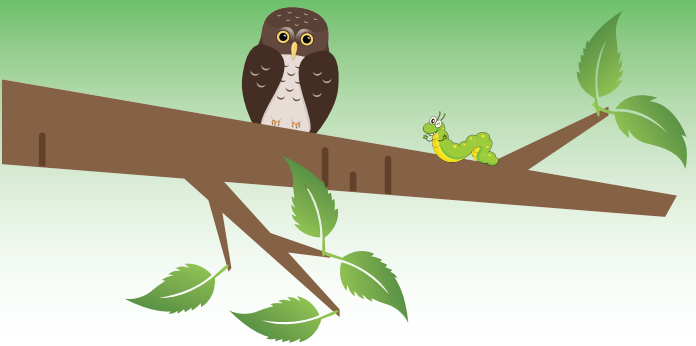

2025

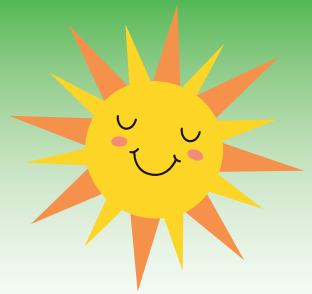

Solstråle 1.–3. trinn

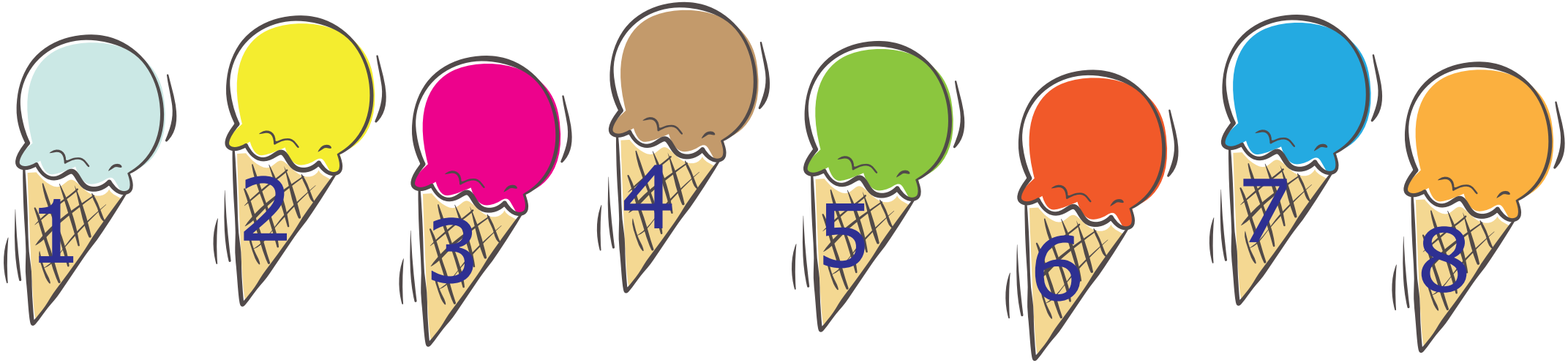

Løysingsord: ___ ___ ___ ___ ___ ___ ___ ___

Matematikk.org

MATEMATIKKSENTERET
Nasjonalt senter for matematikk i opplæringen

OFFSHORE NORGE

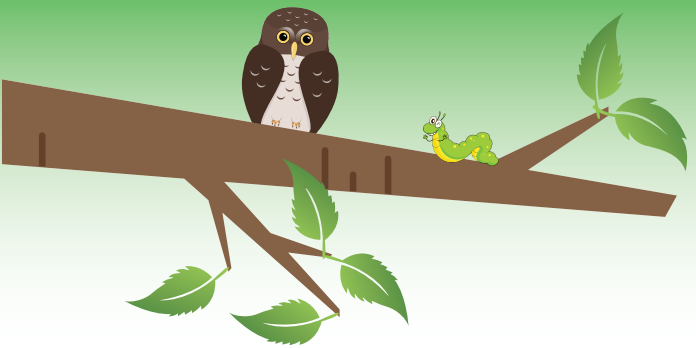

Oppgåve 1

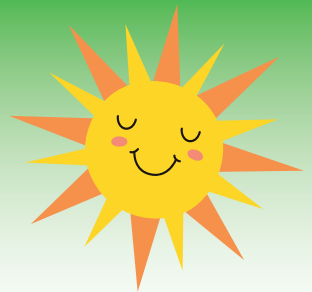

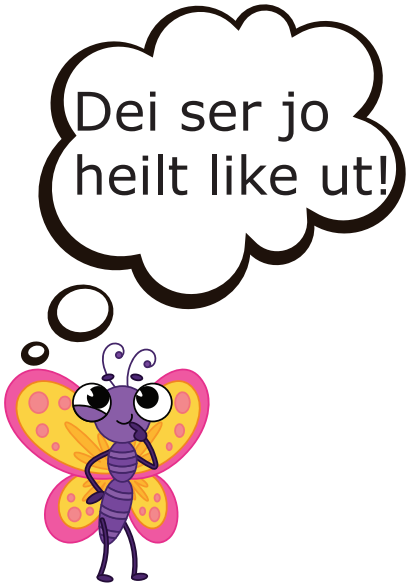

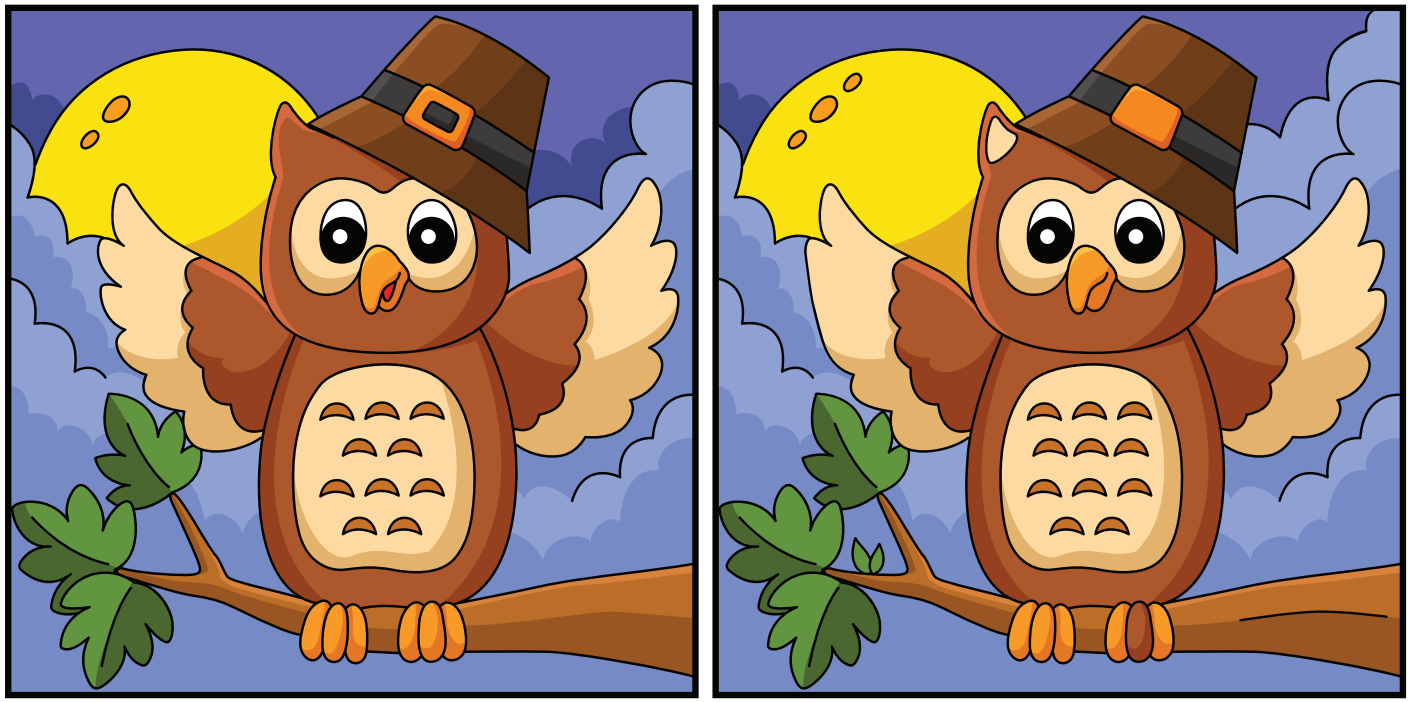

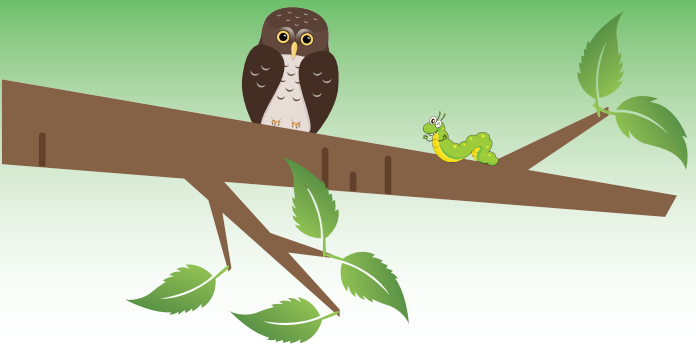

Kor mange forskjellar er det mellom dei to bileta?

5	8	10	12
N	S	K	B

Oppgåve 2

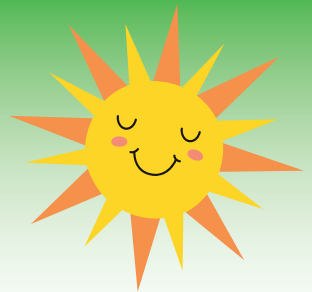

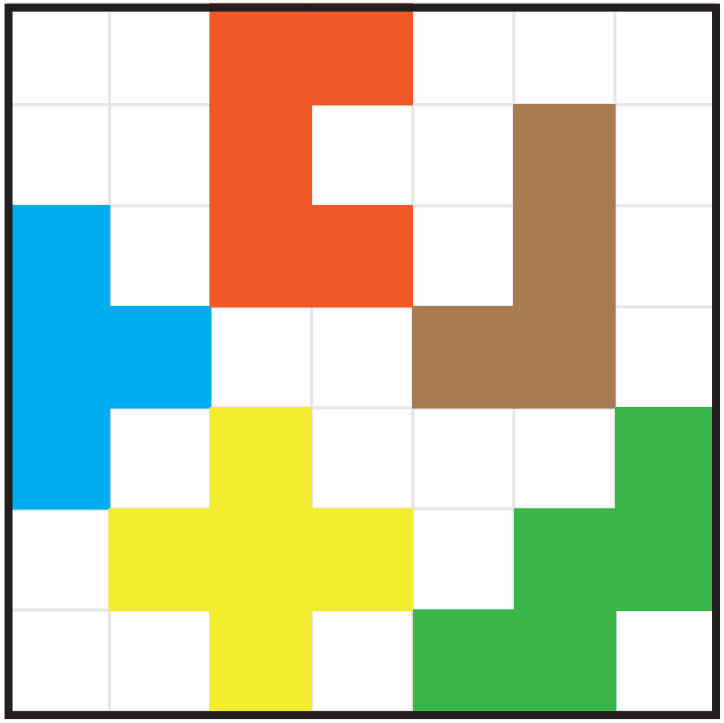

Kva brikke kan du plassere på dei kvite rutene?

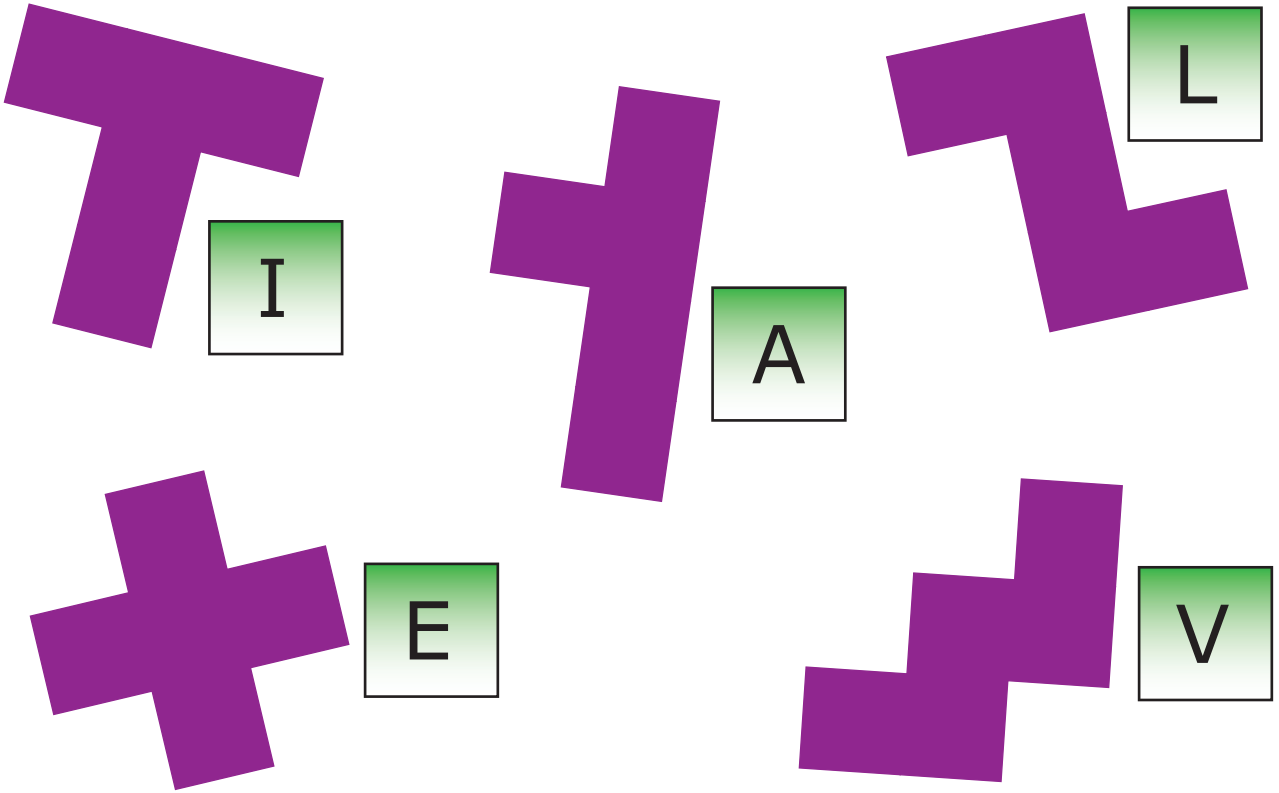

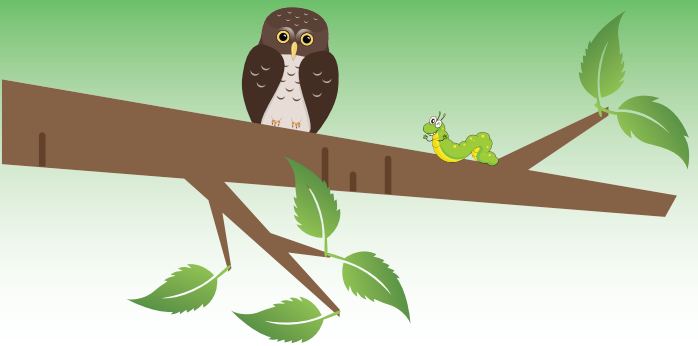

Oppgåve 3

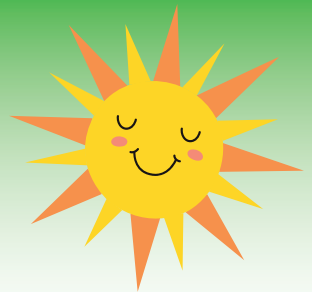

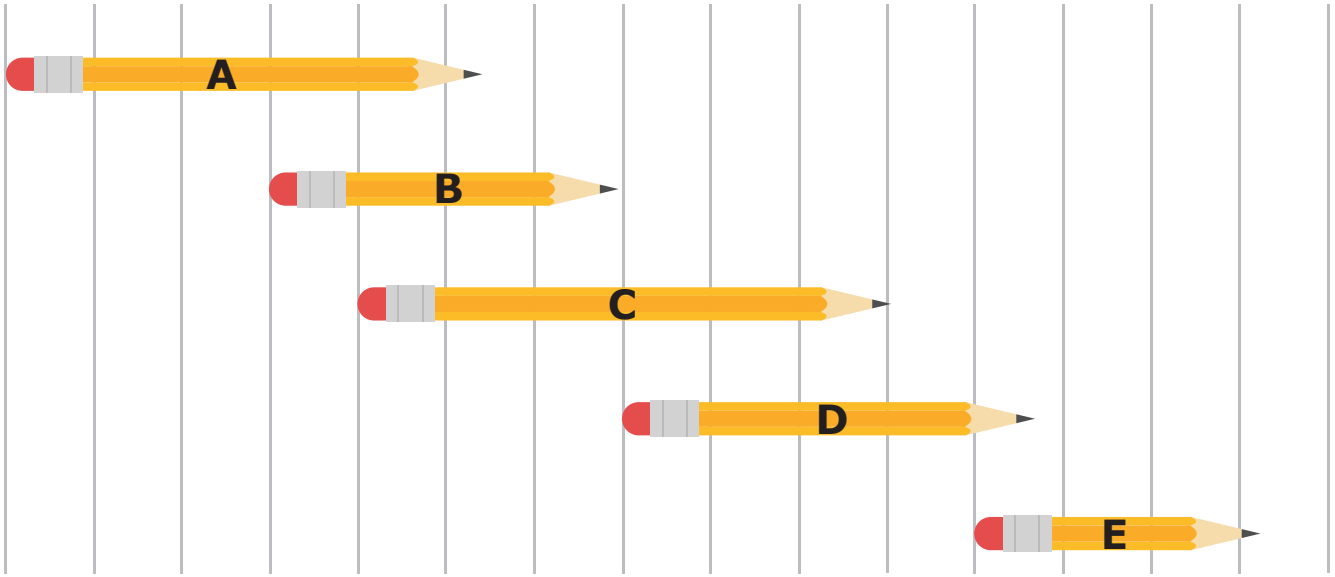

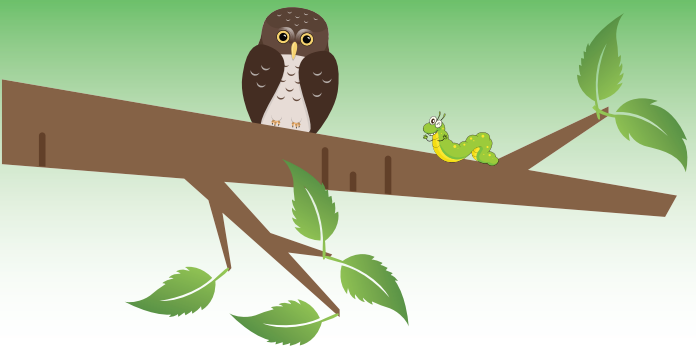

Kva blyant er lengst?

A	B	C	D	E
T	F	I	R	A

Oppgåve 4

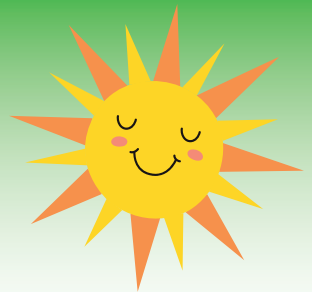

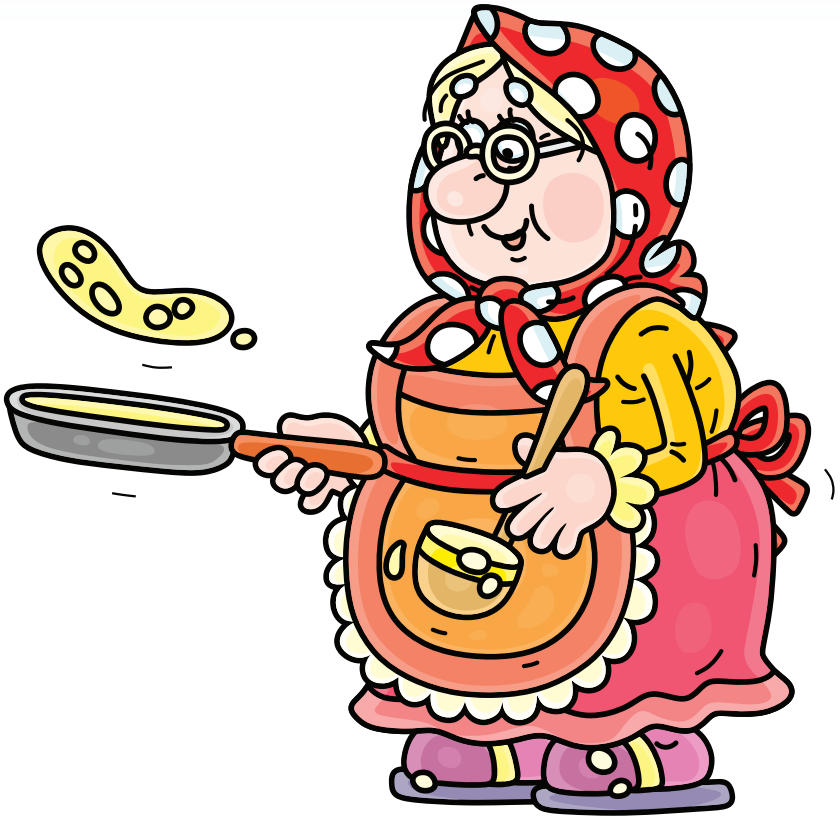

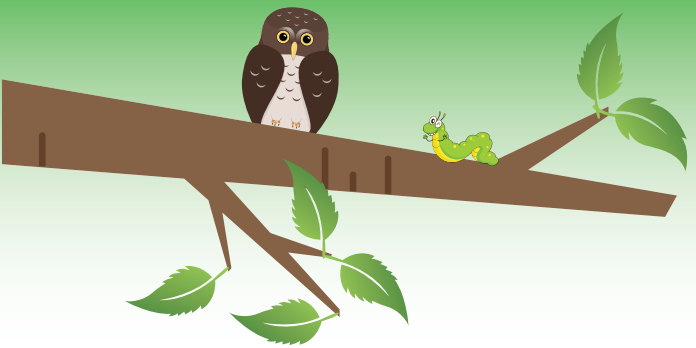

Bestemor steikte pannekaker.
Lene åt fem og Truls åt seks.

Då var det åtte pannekaker igjen.

Kor mange pannekaker steikte bestemor?

11	15	19	21
S	O	T	R

Oppgåve 5

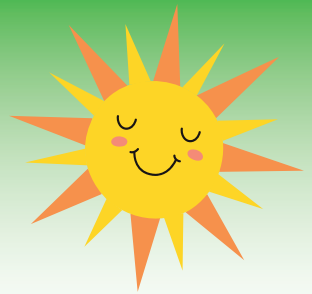

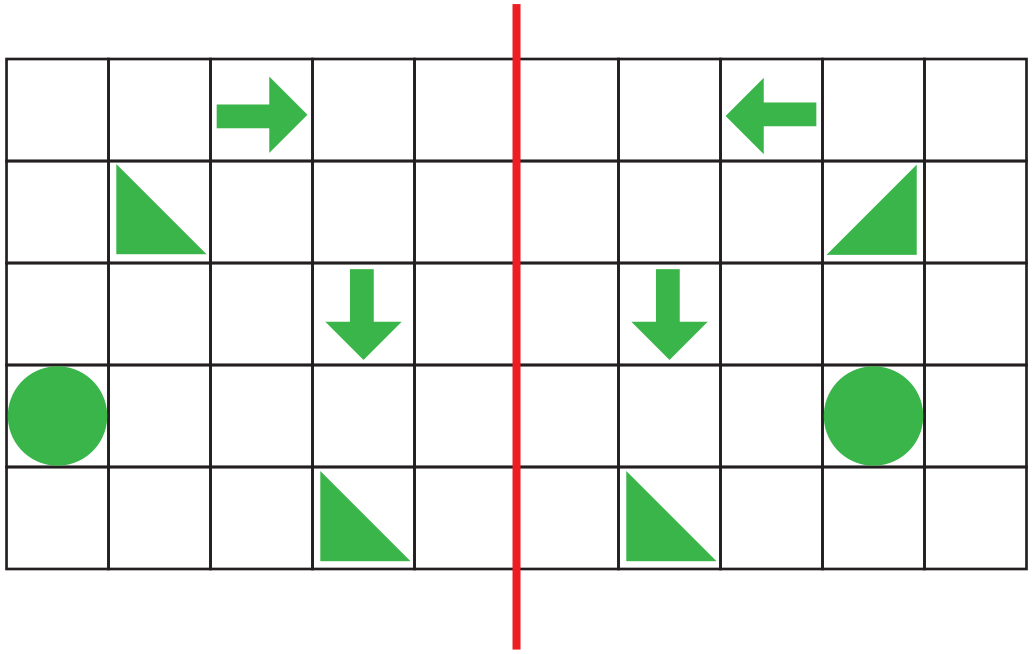

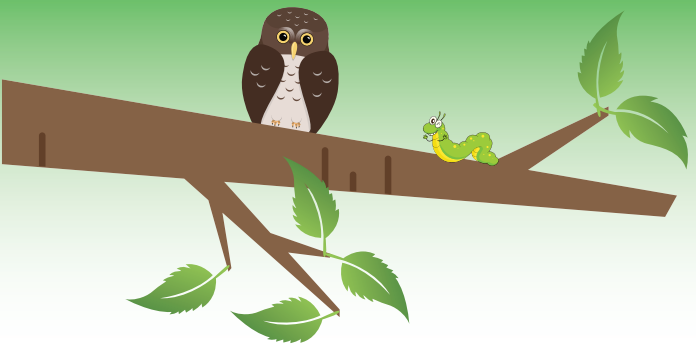

Ulike figurar er teikna på eit ark.

Lilly brettar arket
langs den raude streken.

Kor mange av figurane til venstre vil då nøyaktig dekke ein av figurane til høgre for den raude streken?

1 figur	2 figurar	3 figurar	4 figurar	5 figurar
E	M	V	R	S

Oppgåve 6

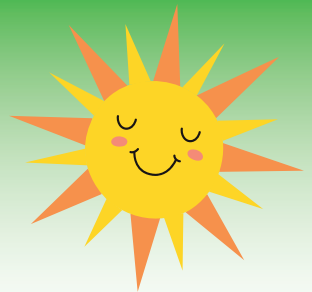

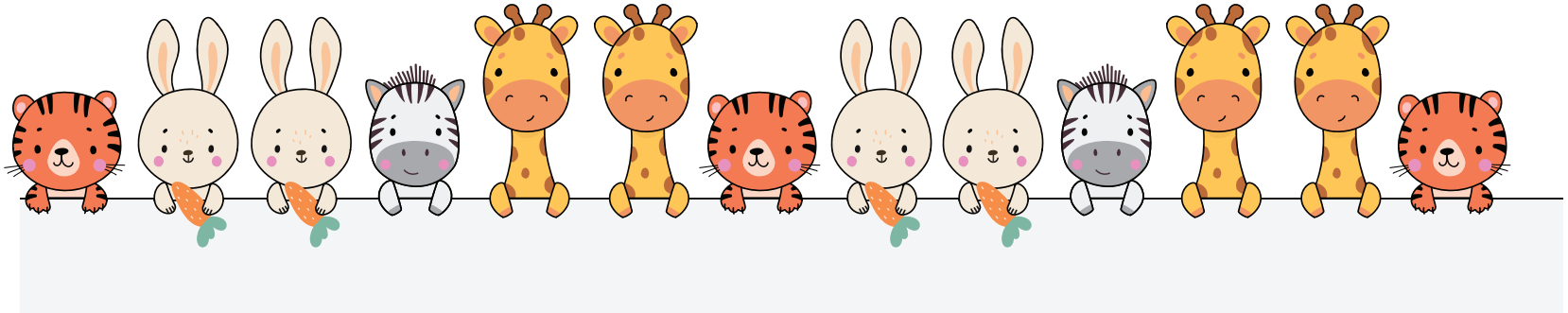

Korleis held mønsteret fram?

R

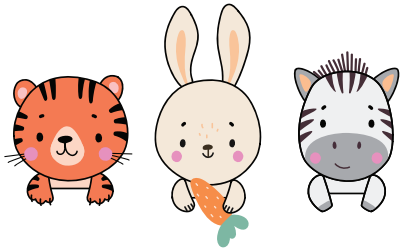

E

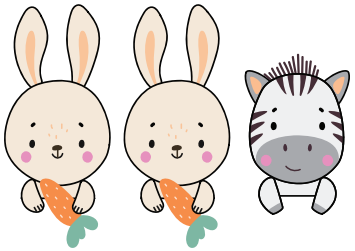

A

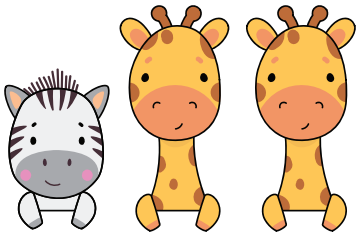

G

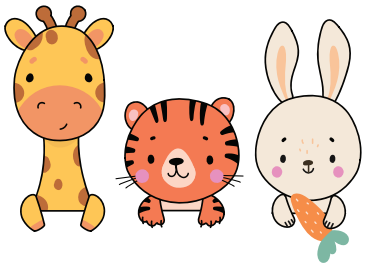

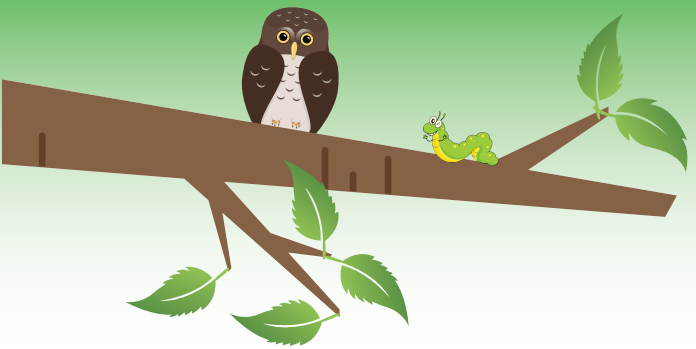

Oppgåve 7

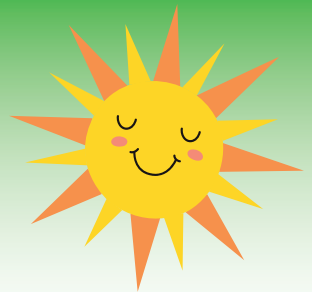

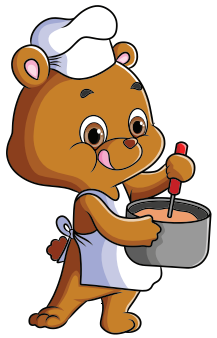

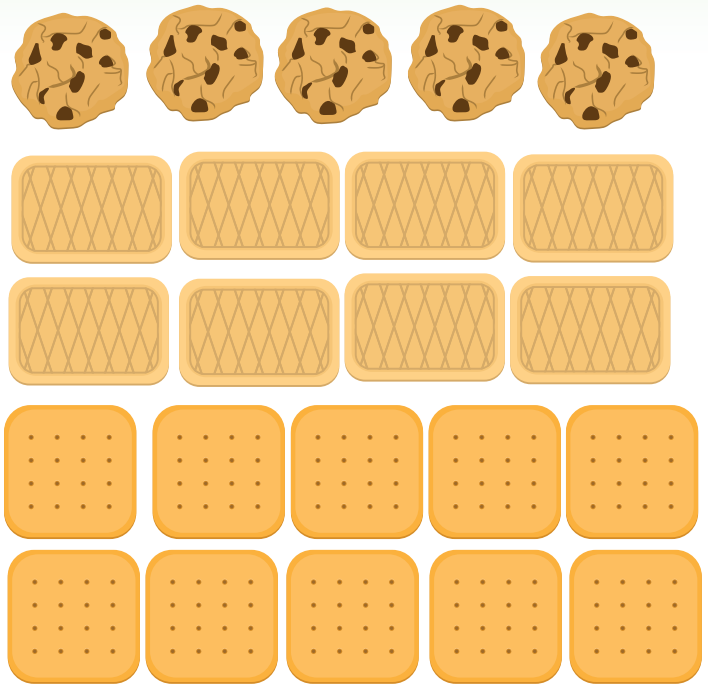

Bamse har bakt mange kjeks:

Han skal pakke alle kjeksa
i boksar slik:

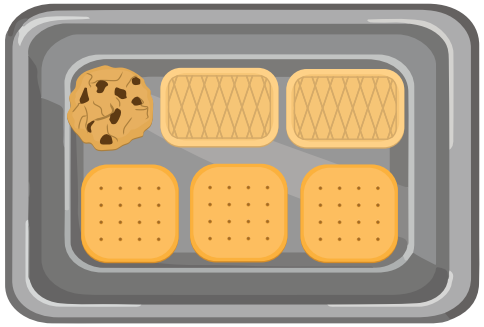

Kva kjeks blir til overs?

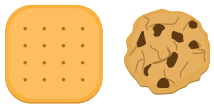

F

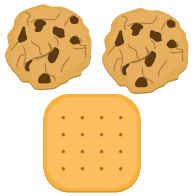

A

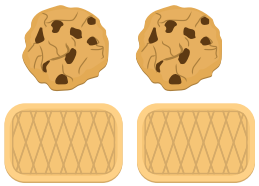

U

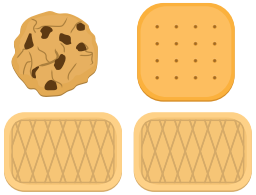

L

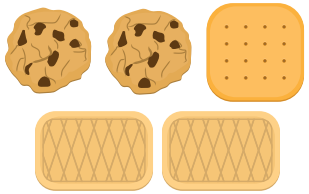

I

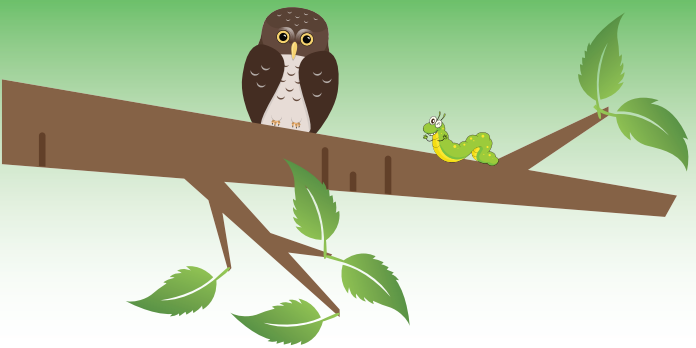

Oppgåve 8

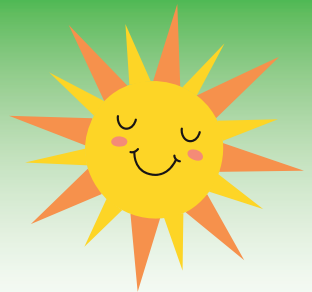

Noah har kasta tre piler på ein blink:

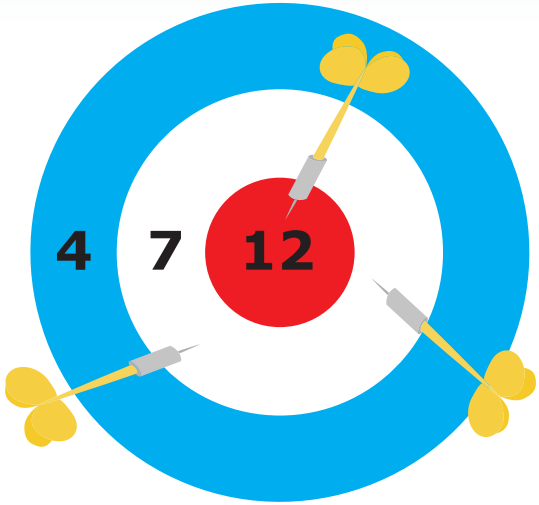

Han kastar tre piler til.
Til saman får han 44 poeng.

Kva blink viser dei tre siste pilene Noah kasta?

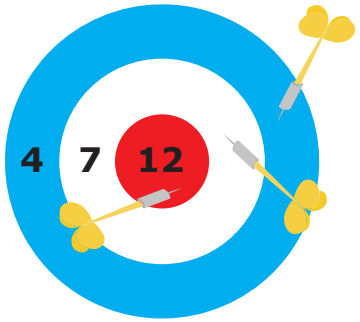

N

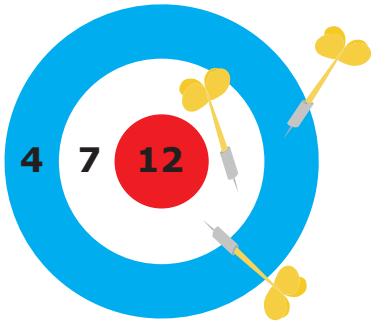

S

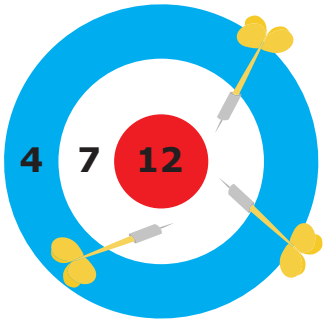

T

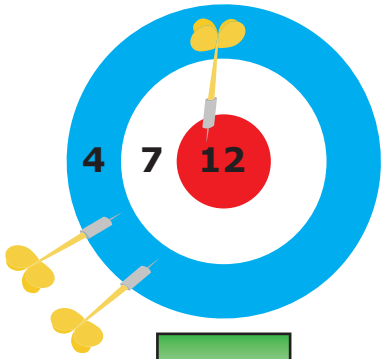

E

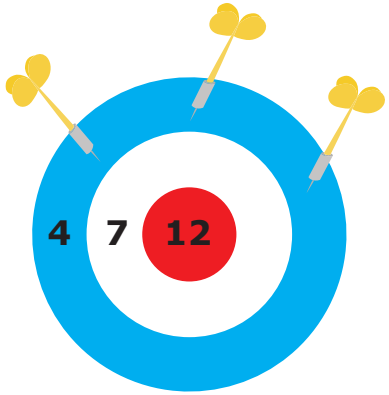

R