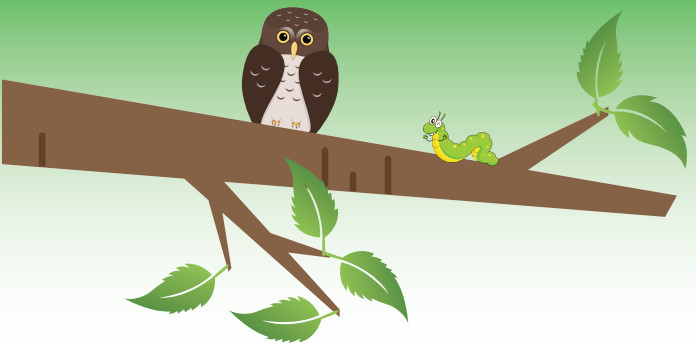

2024

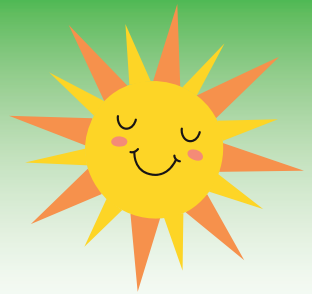

Solstråle 1.–3. trinn

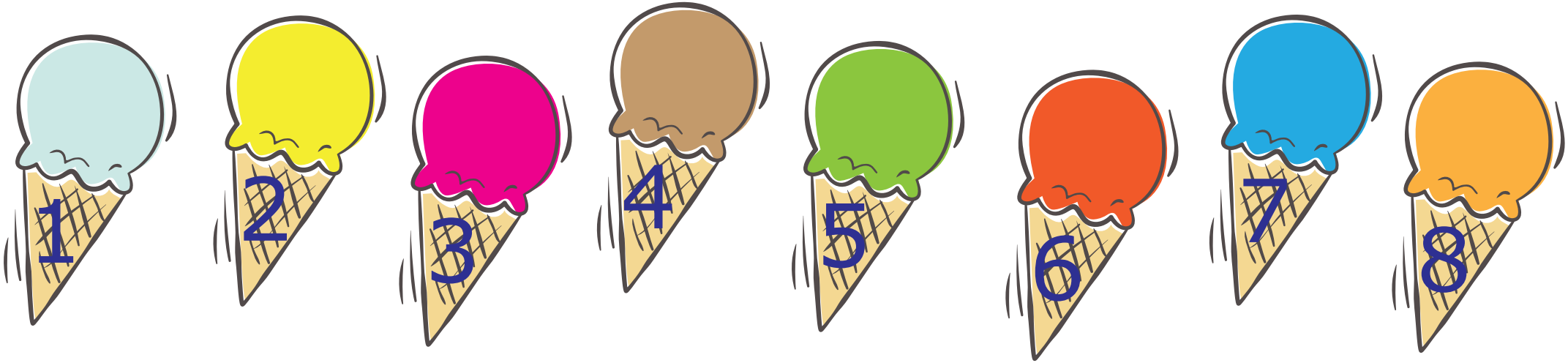

Løsningsord: ___ ___ ___ ___ ___ ___ ___ ___

Matematikk.org

MATEMATIKKSENTERET
Nasjonalt senter for matematikk i opplæringen

OFFSHORE NORGE

asmodee NORDICS

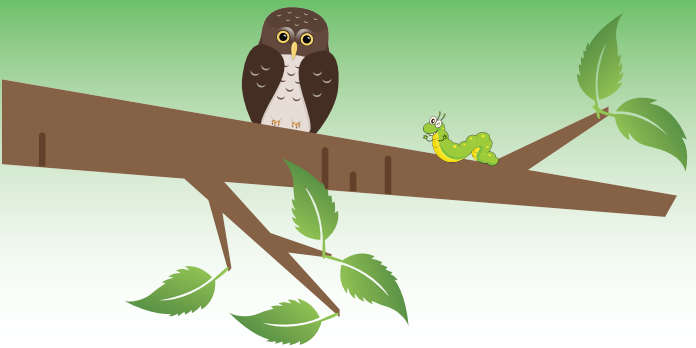

Oppgave 1

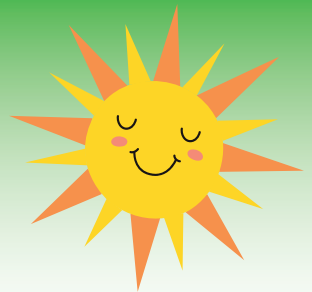

14 barn leker gjemsel i skogen.

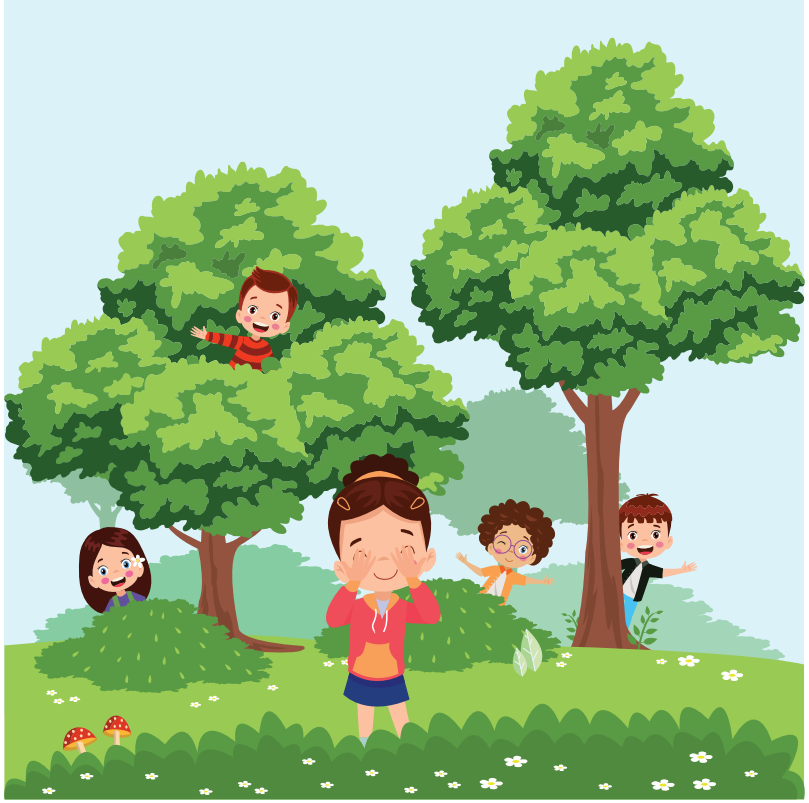

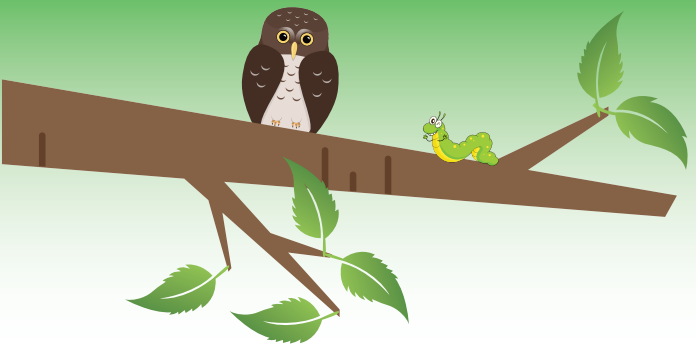

Hvor mange barn har gjemt seg så godt at vi ikke ser de?

4	5	8	9	10
F	A	E	M	T

Oppgave 2

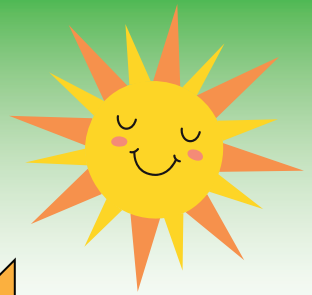

Lilly har et tangram.
Hun pusler bitene til en katt.

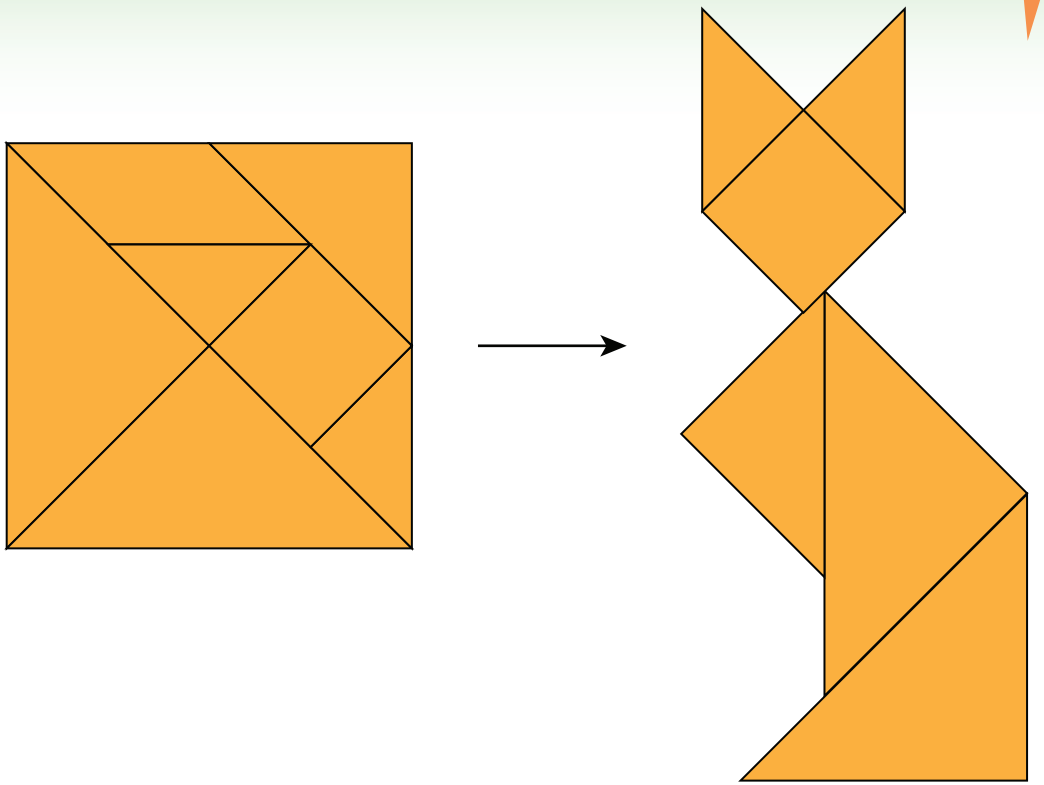

Hvilken bit må hun bruke som hale til katten?

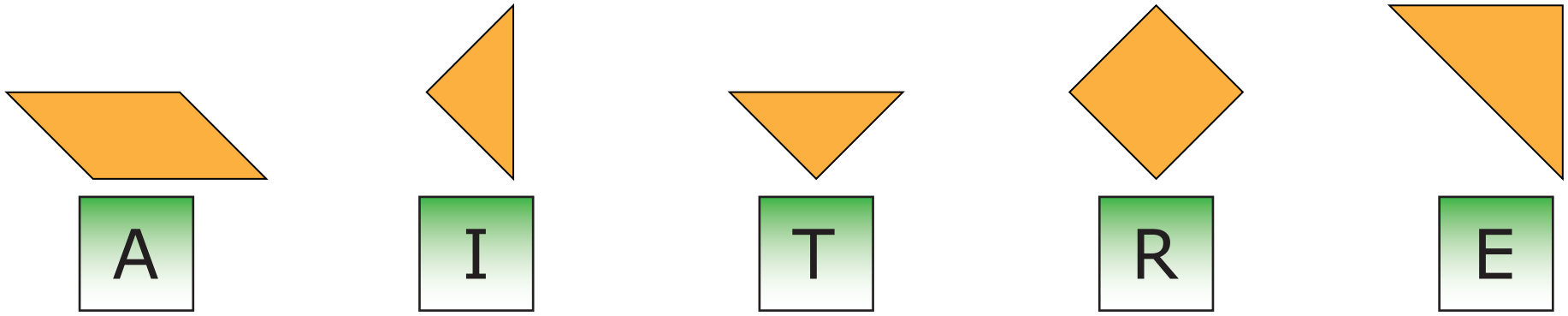

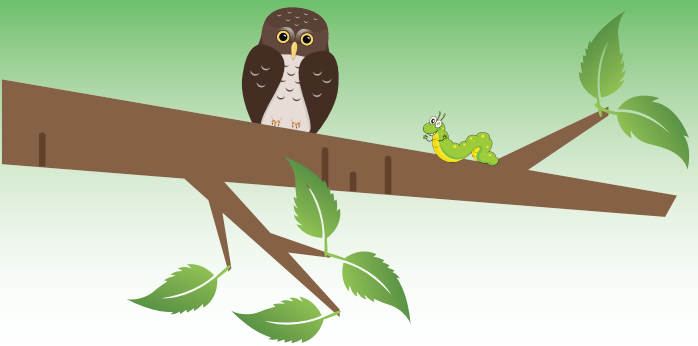

Oppgave 3

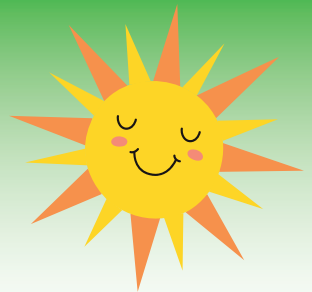

I hver bolle er det fire baller med tall.

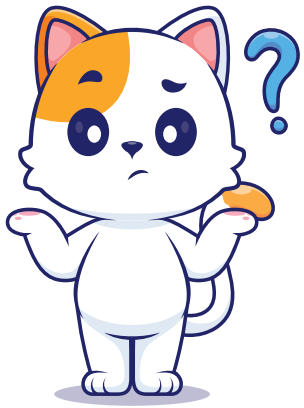

I hvilken bolle er summen størst?

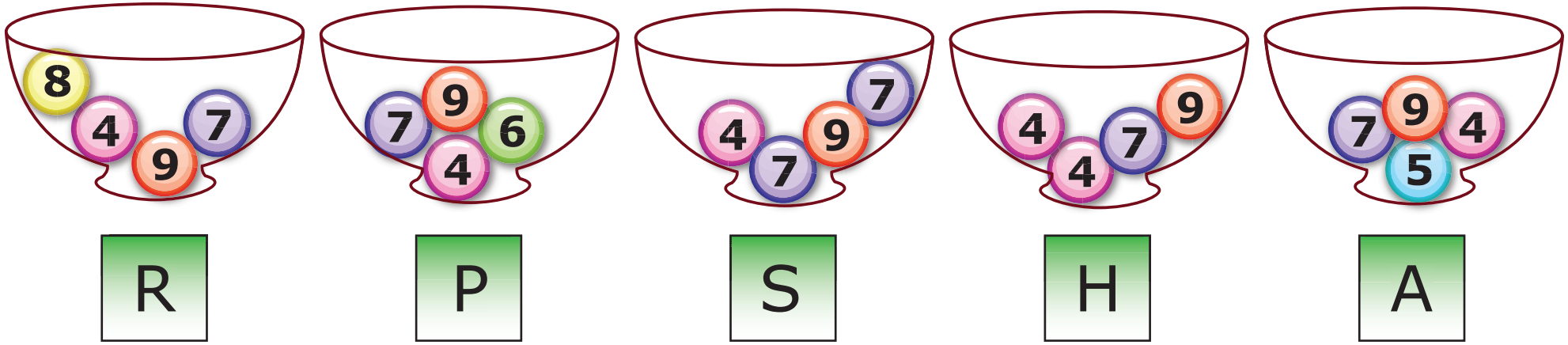

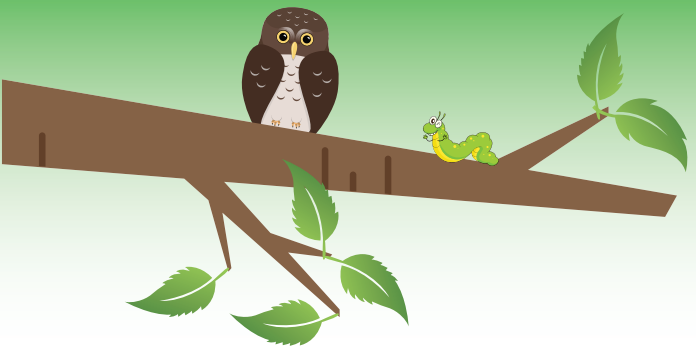

Oppgave 4

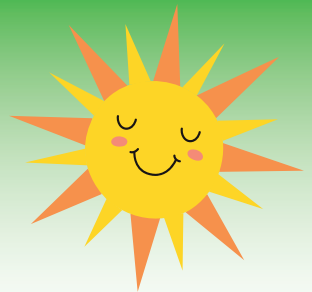

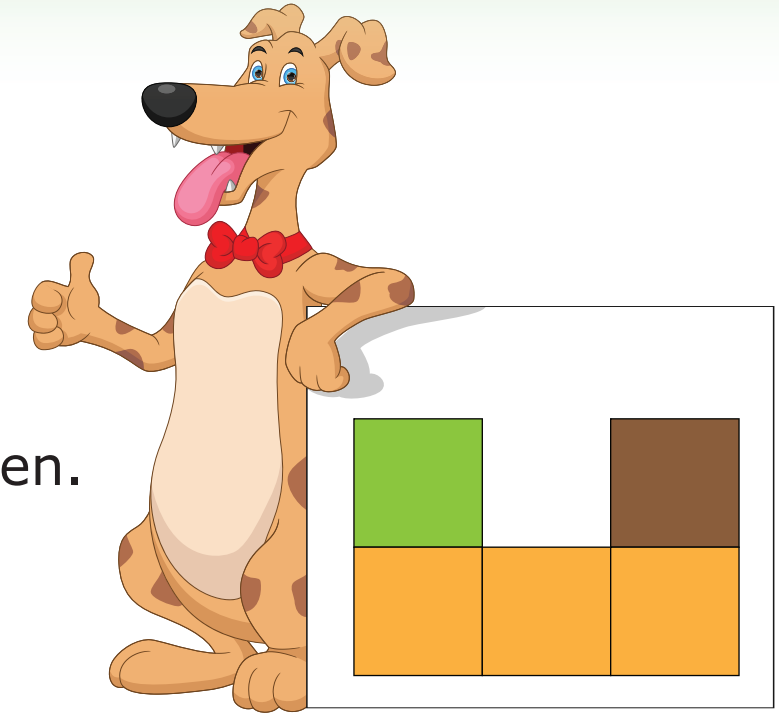

På bildet ser du fem kuber sett fra siden.

Hvordan ser kubene ut ovenfra?

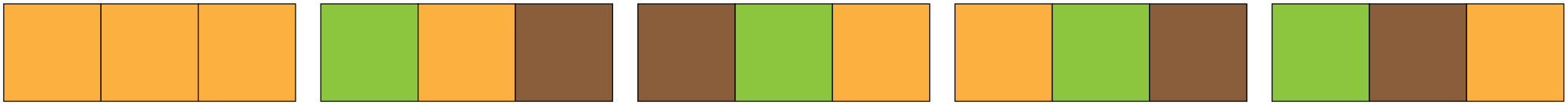

R I E G M

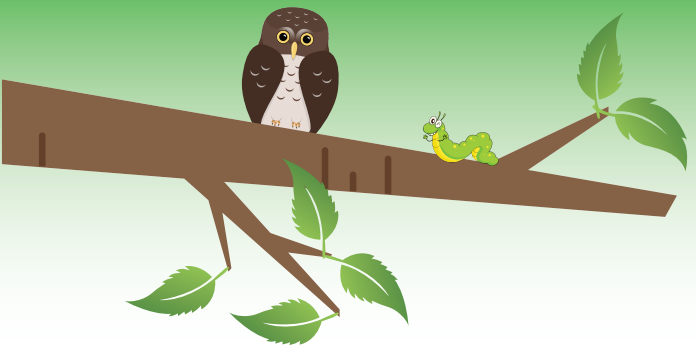

Oppgave 5

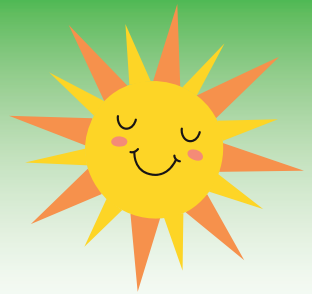

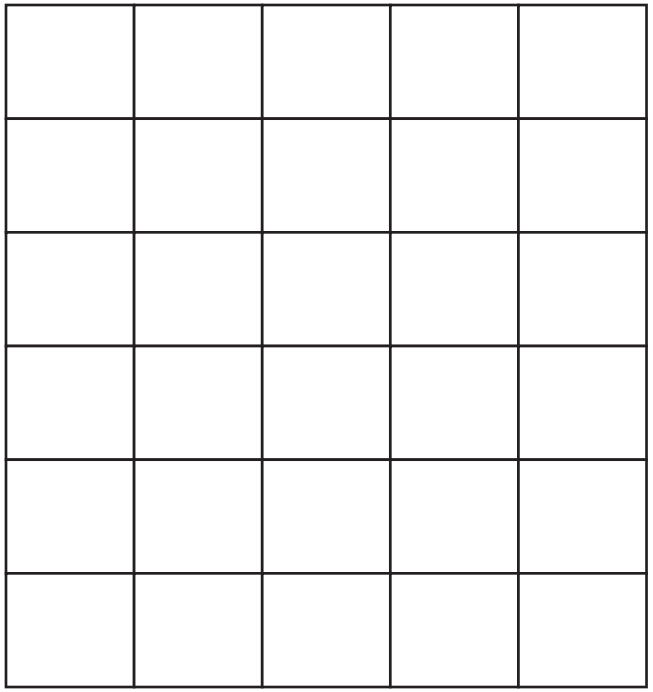

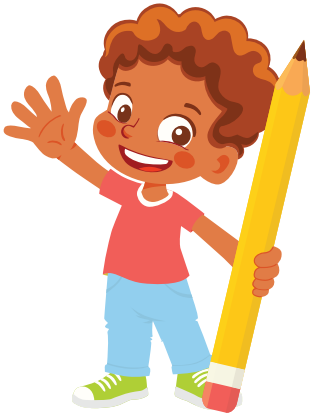

Lukas skal fargelegge alle rutene i to rader.
Deretter skal han fargelegge alle rutene i to kolonner.

Hvor mange ruter blir ikke fargelagt?

8	10	12	18	22
N	A	H	Ø	B

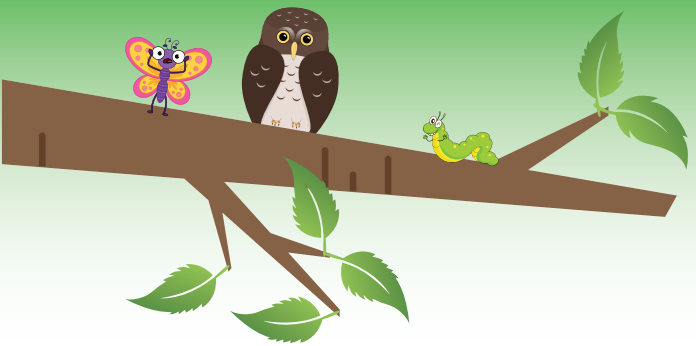

Oppgave 6

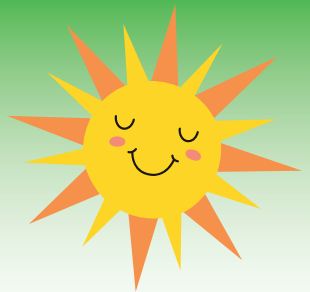

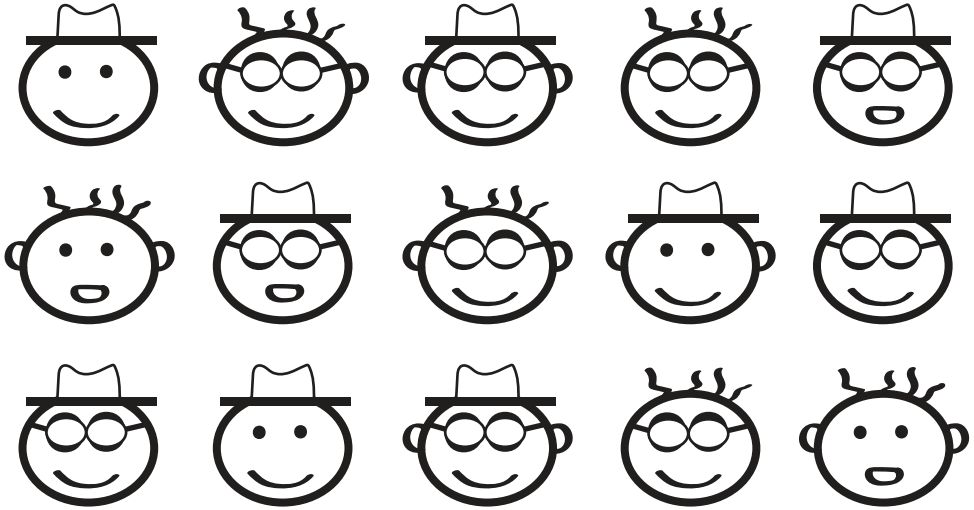

Hvilket ansikt finnes bare én gang?

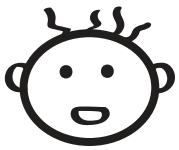

E

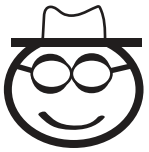

D

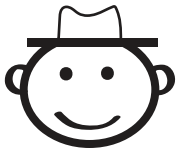

Ø

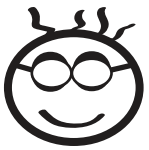

F

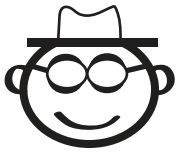

P

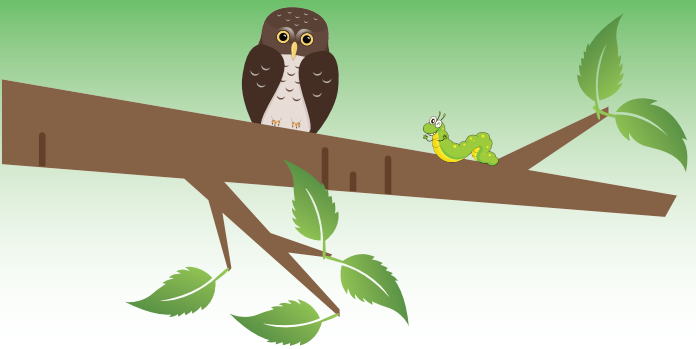

Oppgave 7

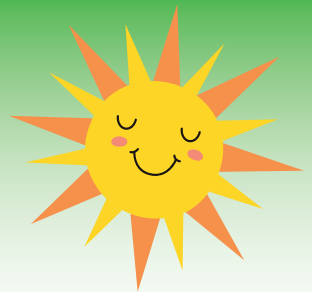

I en dyrehage er det både kameler og dromedarer.
Det er til sammen 10 dyr.
Kamelene og dromedarene har til sammen 14 pukler.

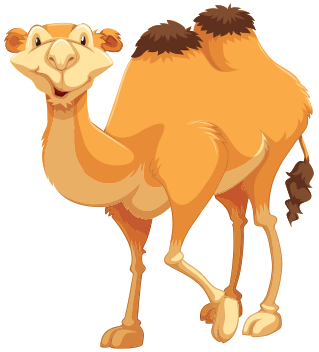

kamel

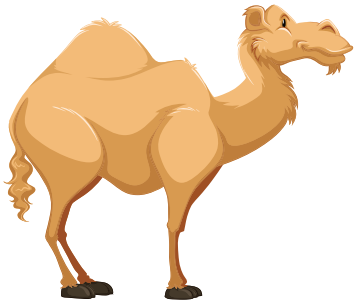

dromedar

Hvor mange av dyrene er dromedarer?

2	4	5	6	8
U	G	E	N	D

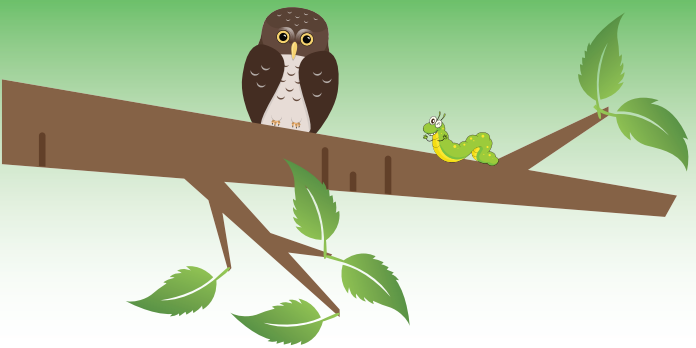

Oppgave 8

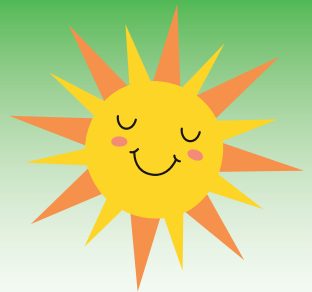

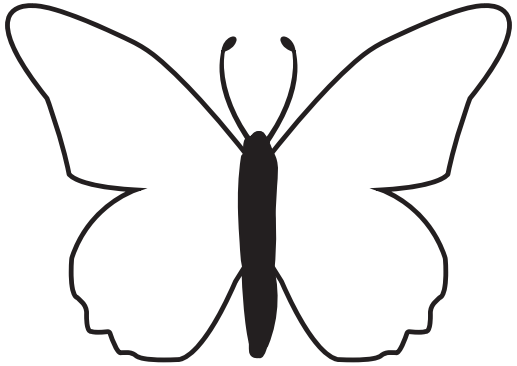

Sofie og Jonas skal dekorere en sommerfugl:

De skal bruke disse klistremerkene:

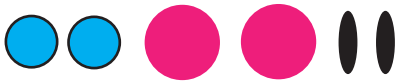

Hvilken sommerfugl kan de lage?

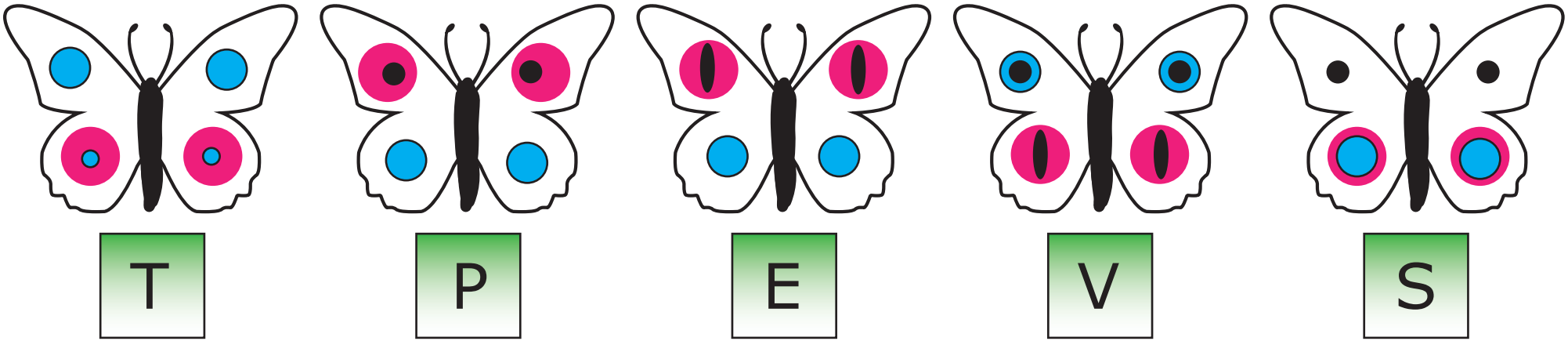